Topic 34. Area

Practice

1. Find the surface area.

a)

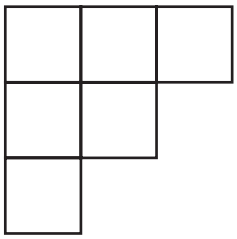

b)

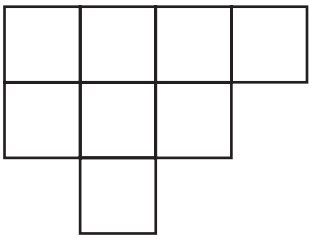

c)

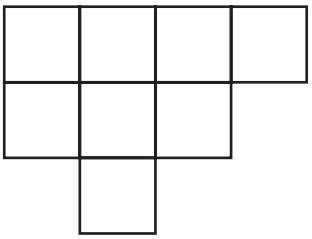

2. Find the area in squares of the shaded pictures.

a)

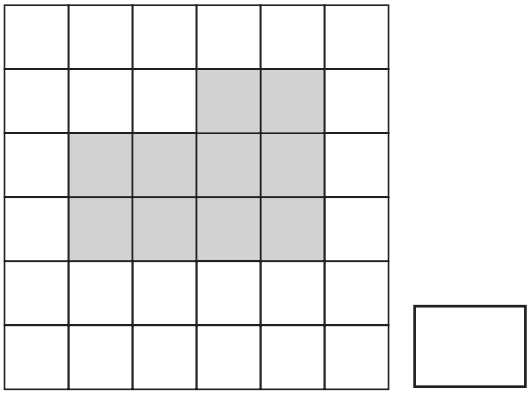

b)

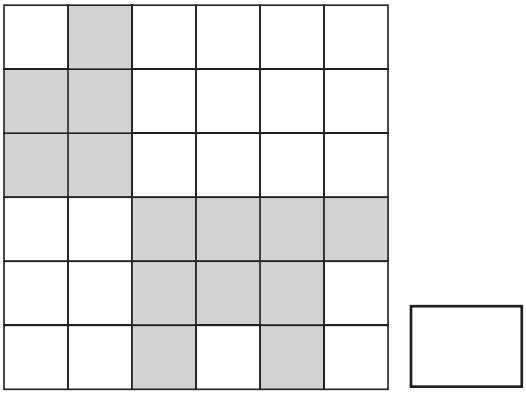

c)

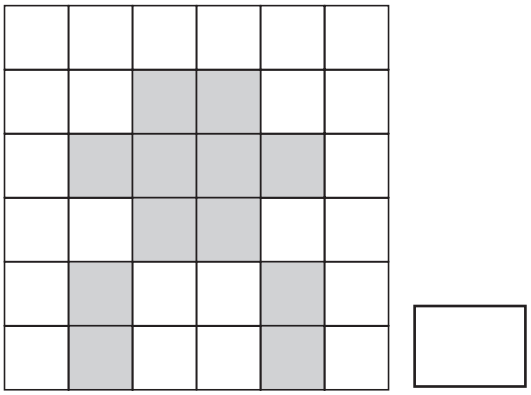

d)

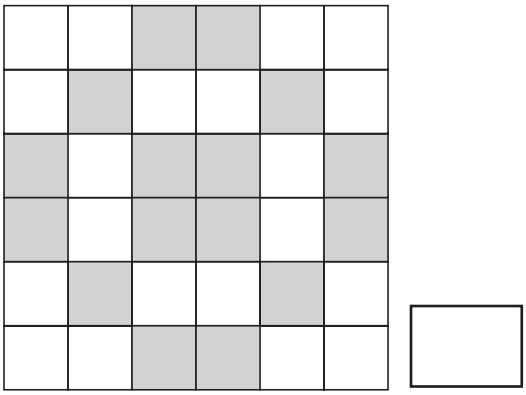

Name: _____ Date: _____

© Gill & Macmillan 2014